Area Worksheet #3 Name:_____

Measure and determine the shaded area in the indicated units

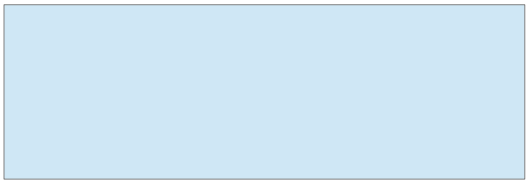

_____ square centimetres

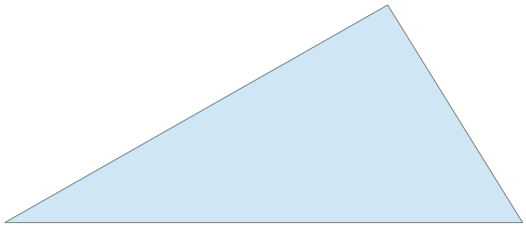

_____ square millimetres

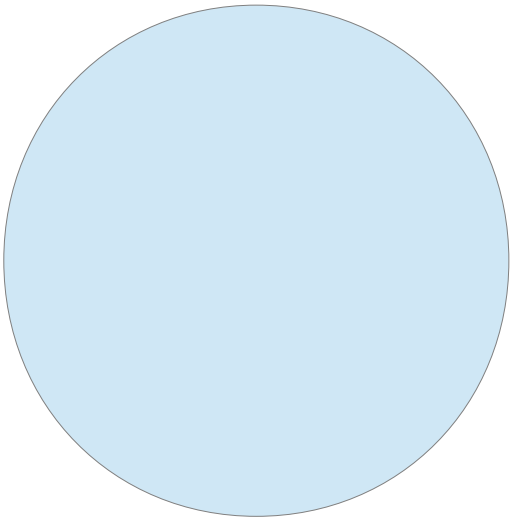

_____ square inches

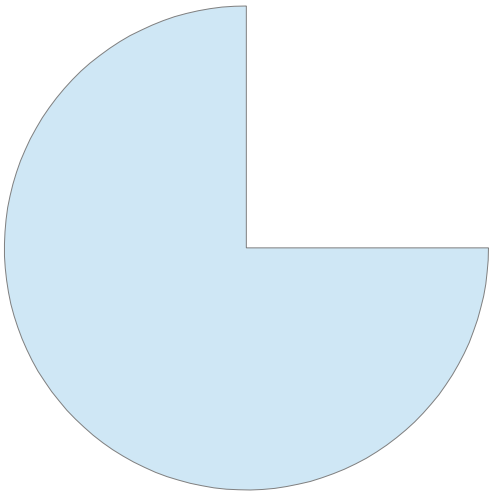

_____ square centimetres

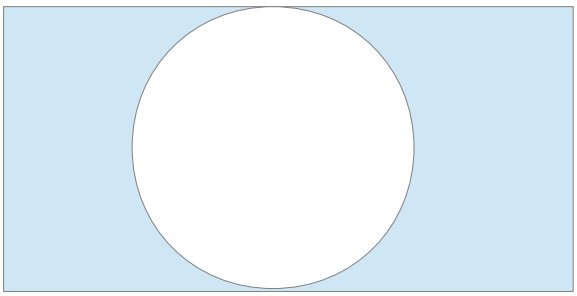

_____ square millimetres

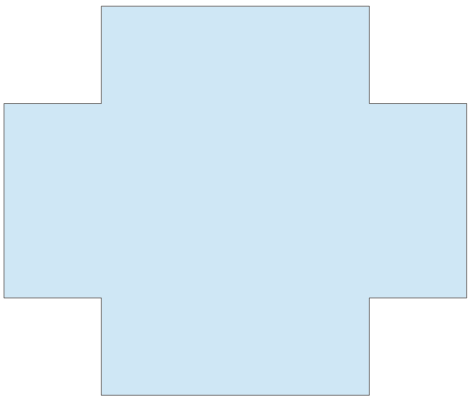

_____ square centimetres